Easter-doku

How quickly can you complete the grid?
The same egg cannot appear twice in any row or column, or within any block of 6 cells.

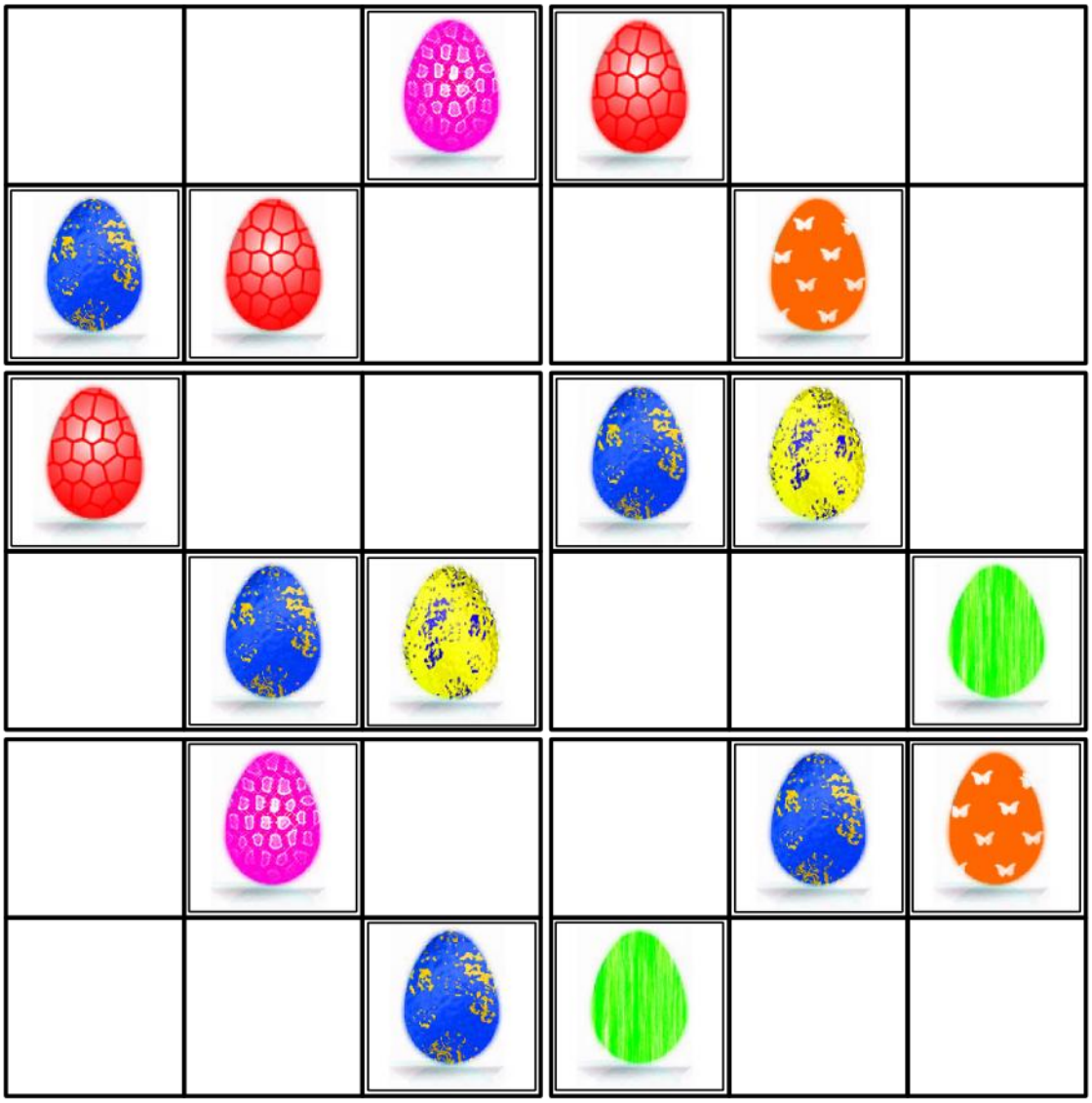

mathsticks.com

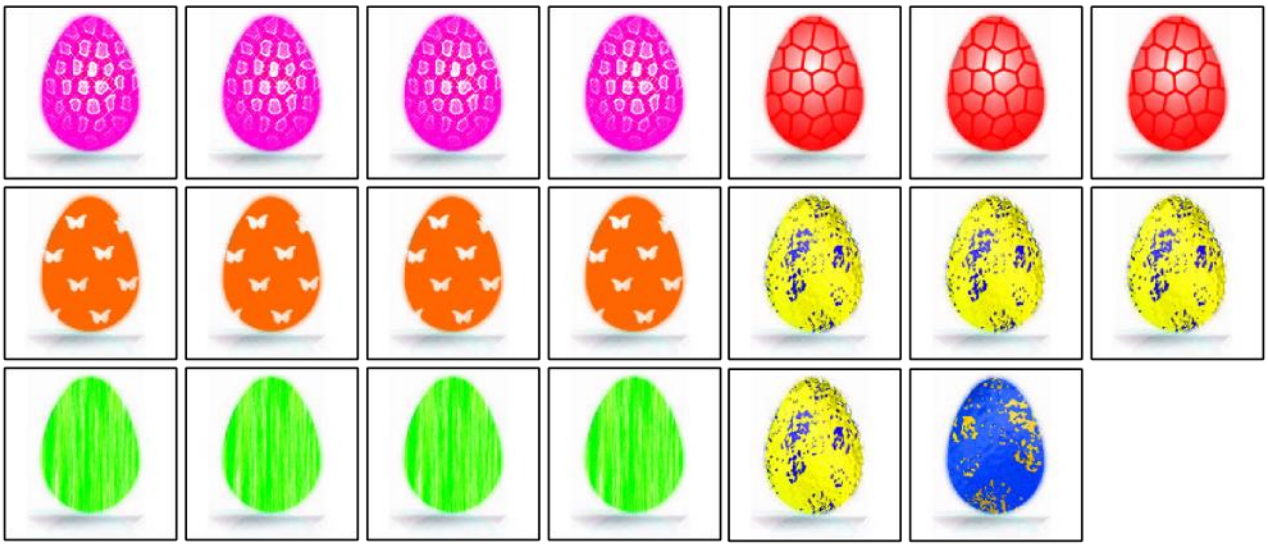

Easter-doku

How quickly can you complete the grid?
The same egg cannot appear twice in any row or column, or within any block of 6 cells.

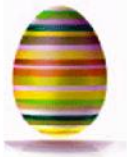	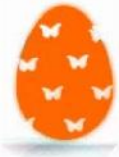		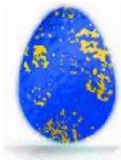	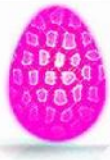	
				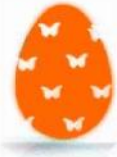	
	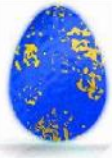	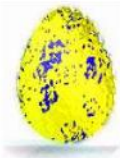			
	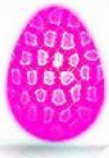			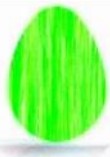	
	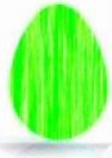				
	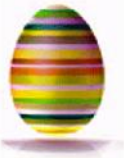	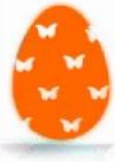		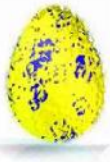	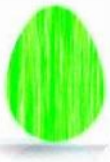

mathsticks.com

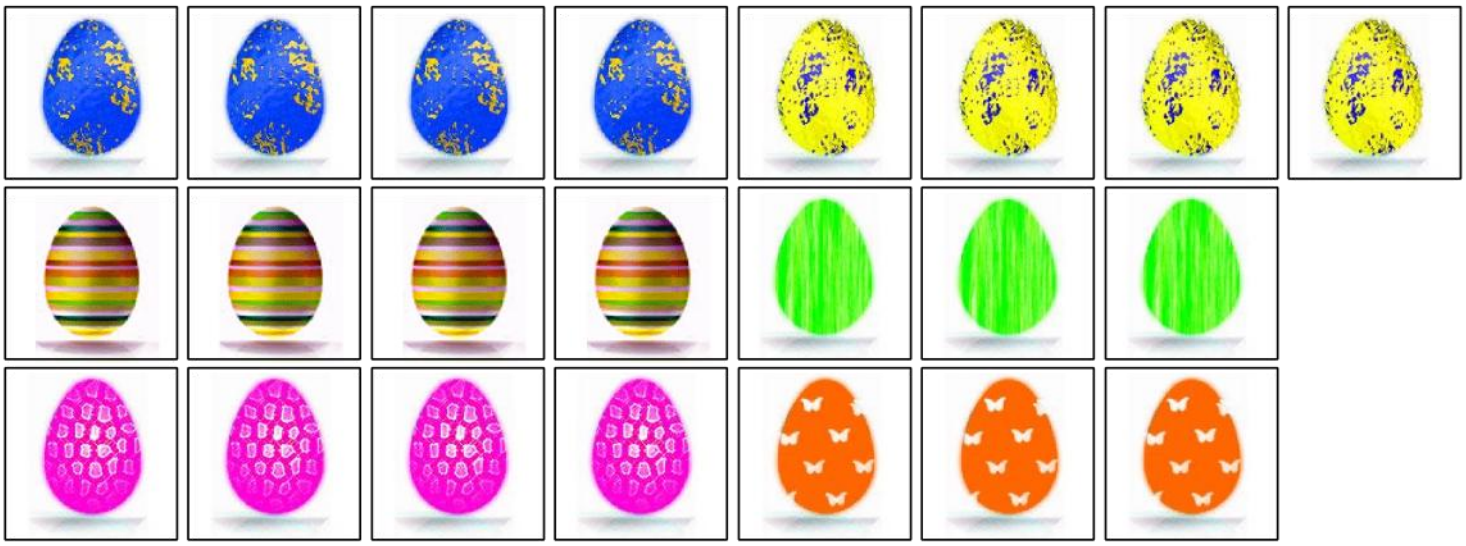

Easter-doku

How quickly can you complete the grid?
The same egg cannot appear twice in any row or column, or within any block of 6 cells.

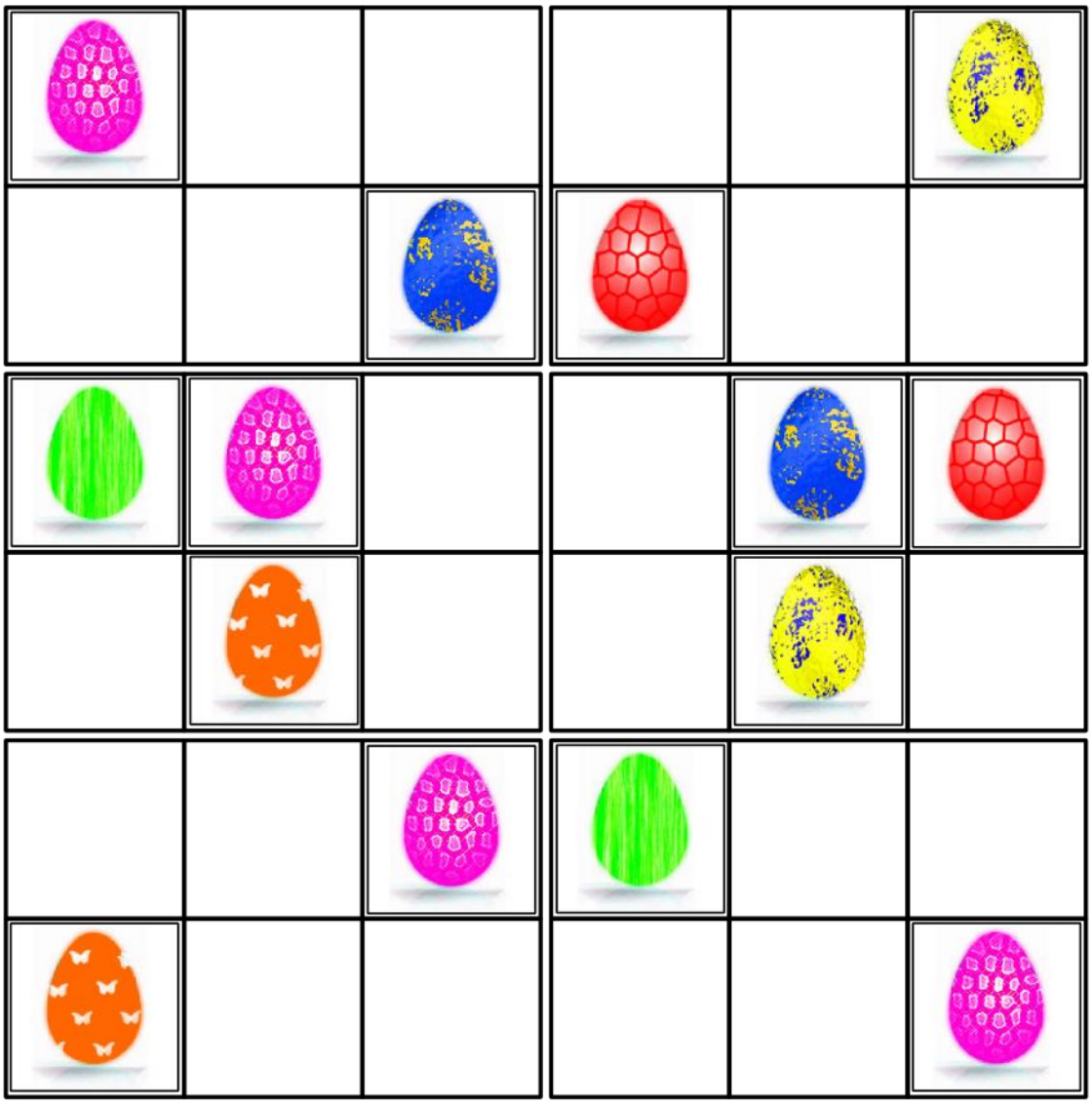

mathsticks.com

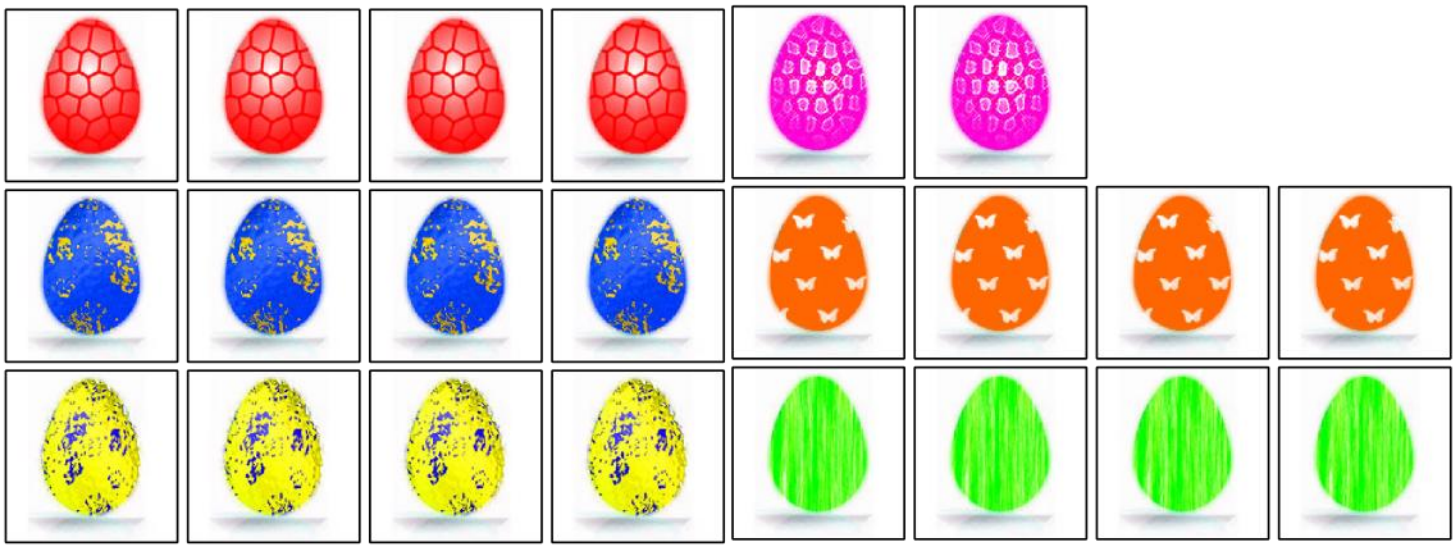